DUSP 11.203 Frank Levy
Microeconomics October 21, 2010

Answers to Problem Set #5

1)

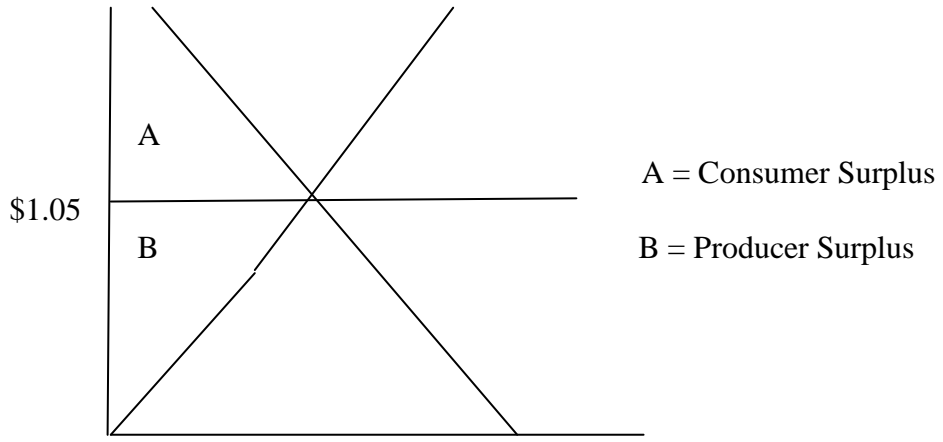

Begin with a market for rice in the small country of Buras. The Buras rice market is supplied only by domestic farmers who have a standard upward sloping supply curve. (For simplicity, we will assume these farmers can adjust their supply immediately). Consumers have a standard downward sloping demand curve and market equilibrium is reached at $1.05/lb.

Answer:

b)

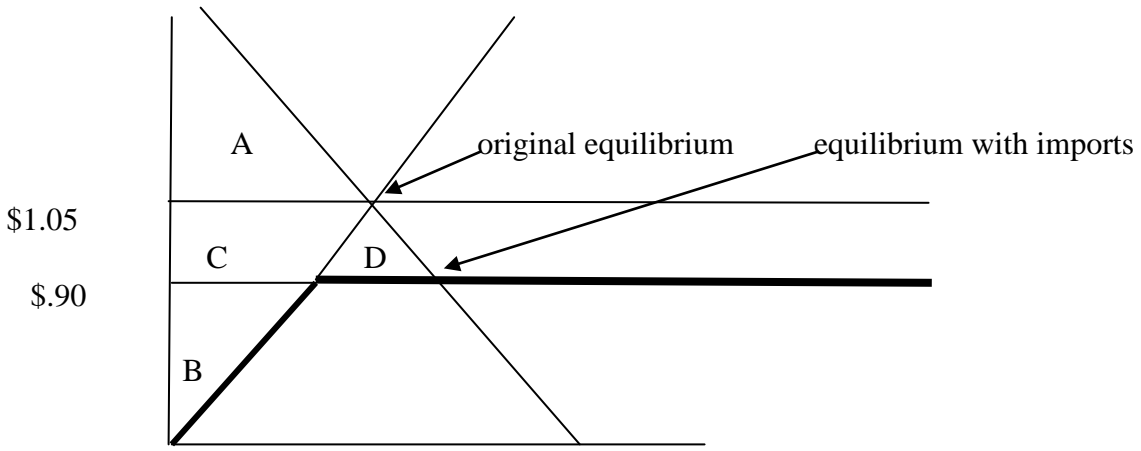

Now assume that the Buras opens itself up to international trade. The world market price for rice is $.90 per pound. Because Buras is small, its demand will have no effect on the world price so you can assume it faces an international supply curve for rice that perfectly elastic at $.90 per pound. Show what changes occur in consumer surplus and the producer surplus of Buras farmers because of this international trade. (Do not consider the surplus of farmers in other countries).

Answer: The import market means the supply curve for rice becomes perfectly elastic at $.90 – i.e. consumers can buy as much rice as they want at $.90 cents a pound so the new equilibrium is now where the demand curve = $.90. Given this possibility, these are the changes:

	Before Imports (P = $1.05)	After Imports (P = $.90)
Consumer Surplus	A	A + C + D
Domestic Producer Surplus	B + C	B

c)

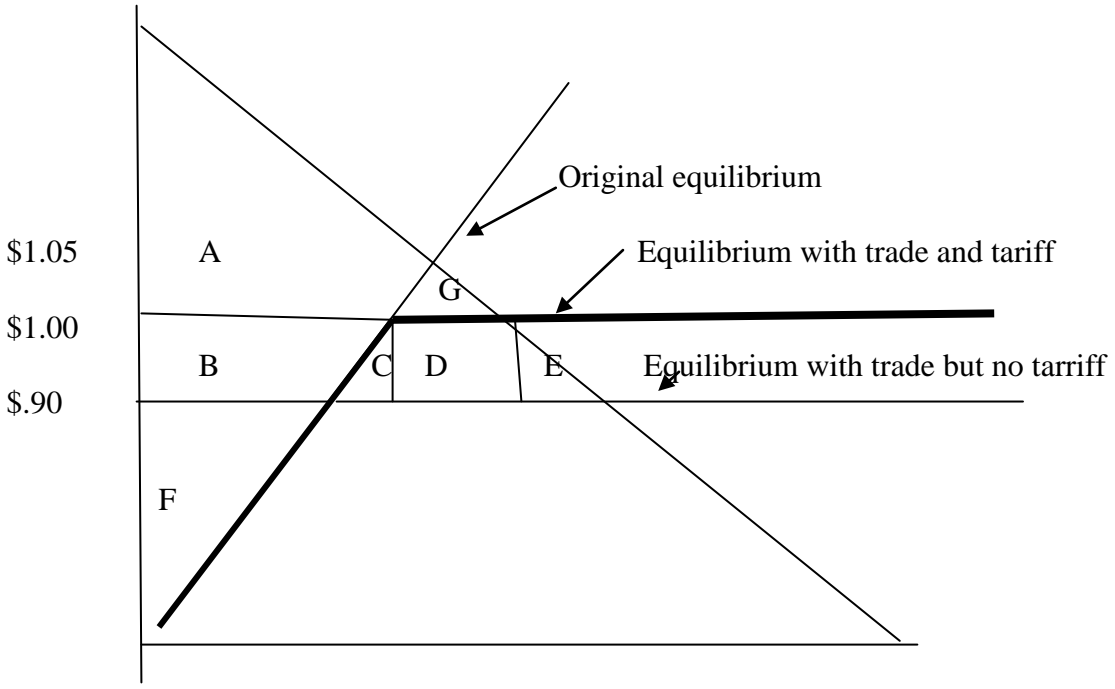

Bowing to the protests of Buras rice farmers, the government imposes a $.15 per pound tariff on imported rice so that each pound of imported rice has $.15 added to its price. Using appropriate diagrams show what changes this tariff makes in the consumer surplus and Buras farmers' producer surplus you had in (b). Can you identify the tariff revenue in your graph? If so, how should that be counted?

Answer: **I MADE A MISTAKE IN WRITING UP THIS QUESTION. I had meant to Let the tariff to $.10 in which case the graph would have looked like the drawing below. In that drawing, the area D is the tariff revenue which should be counted as a benefit along with consumer and producer surplus while C, G and E are deadweight loss.**

	With Trade but no Tariff	With Trade and Tariff
Consumer Surplus	A + G + B + C + D + E	A + G
Domestic Producer Surplus	F	F + B
Tariff Revenue	-	D

(C and E are deadweight losses due to imposition of the tariff. In other words, they are lost from consumer surplus but don't become either parts of domestic producer surplus or tariff revenue.

2) **NOTE: This problem involves very simple marginal and average costs curves that don't have the standard "U" shape so that you can work the problem in algebra.**

The Cape Cod National Seashore District is about to open a new park, Tranquility Beach. District officials want food to be sold at the beach but are unsure of how best to organize sales. Initially, the officials decide that the only food to be sold on the beach is fried clams rolls produced in small, tasteful clam shops. The state has done a study of clam shops and determined that their cost structure is:

Av. Cost/Clam Roll = Marginal Cost/Clam Roll = $2.00/Clam Roll.

Both AC and MC are constant for all levels of output up to 200 clam rolls per day, the capacity of a small tasteful clam shop.

The state has also done a market analysis and finds that the total demand for clam rolls from all beach goers can be written as:

P = $10.00 - .002Q Where P is the price per clam roll
Q is the number of clam rolls sold per day.

a) Using the information above, draw the average and marginal cost curves of a traditional clam shop.

Answer (see graph below) AC = MC = a constant $2.00 per clam roll. (Because Average Cost is a constant $2.00, $2.00 is also the value of minimum average cost.)

b) Suppose anyone can open a clam shop on the beach. What will be the equilibrium price of clam rolls, the profit per shop and the total number of clam rolls sold per day?

Answer: (see graph below): This is a case of perfect competition where clam shops will keep entering the industry until clam shops in the industry are breaking even. To calculate the answers, begin with the fact that breaking even means Price = Average Cost = $2.00.

So we know from the outset that equilibrium price = $2.00 and profit per shop will be zero since they are all breaking even.

To calculate the number of clam rolls per day, we can plug the $2.00 into the industry demand curve:

$2.00 = $10.00 - .002Q or .002Q = $8.00 or Q = 4000 clam rolls sold per day.

c) After several months the state decides Tranquility Beach looks too commercial. To remedy the situation, it announces that only four tasteful clam shops will be allowed to operate and the rest of the shops will have to close. The four lucky shops will be chosen by lottery and as before, each shop will be able to produce no more than 200 clam rolls per day. Assuming the shops do not cooperate with each other and act as price takers, what will be the equilibrium price of clam rolls, the profit per shop and the total number of clam rolls sold per day?

Answer: (see graph below). If only four shops are allowed to produce 200 clam rolls apiece, we know that 800 clam rolls will be sold per day and the industry supply curve will be perfectly inelastic at 800 clam rolls. (The supply curve would not look like this if the price of a clam roll fell below $2.00 but with so few clam rolls on the market, we can be pretty sure the price will not fall that low.)

To determine the equilibrium price, substitute 800 clam rolls into the demand curve:

P = $10.00 - .002*800 = $10.00 – $1.60 = $8.40 per clam roll.

Profit per shop = 200*($8.40 - $2.00) (i.e. quantity multiplied by (price – average cost) = $1,280 profit per shop.

d) A few months later Citizens for Good Snacks (CGS) writes the state legislature to complain that by limiting the number of shops and the number of clam rolls, the state has totally mismanaged food sales on Tranquility Beach. "Believe it or not," they argue, "if the state let one of these shops run clam roll sales as a pure monopoly without a 200 clam roll limit, consumers would be better off than they are with the current situation."

Explain why you agree or disagree with the CGS statement. Assume in your answer that the

monopoly firm would retain the same cost structure with AC = MC = $2.00 per clam roll at any level of output.

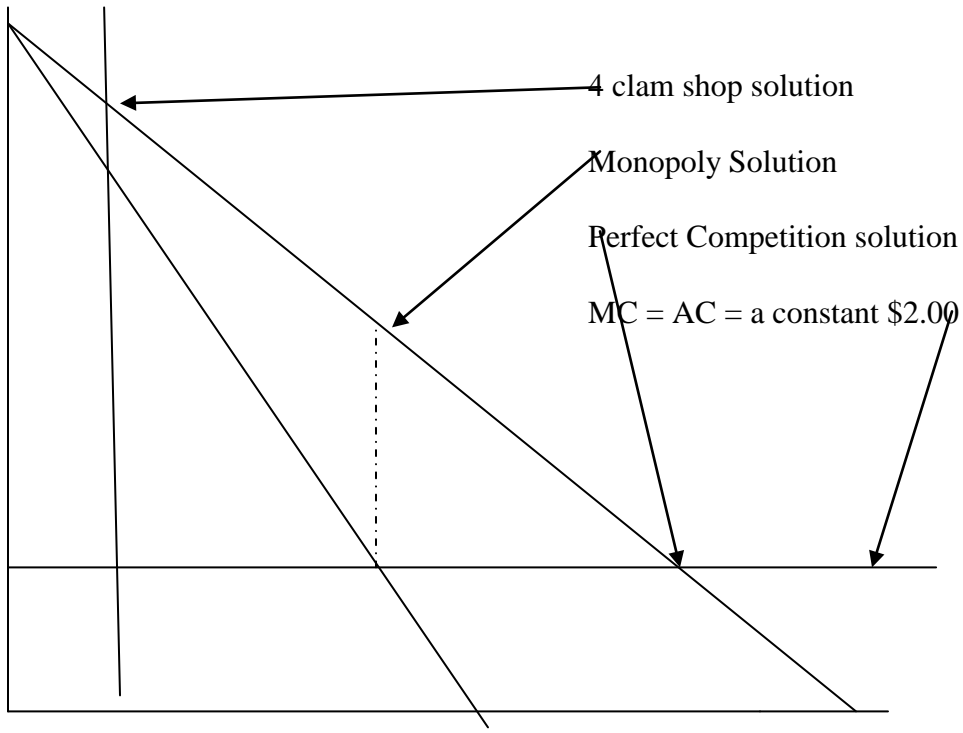

Answer: (see graph below). If one shop ran the market as a monopoly with no 200 limit on production, they would choose output by setting marginal revenue = marginal cost.

We know MC = a constant $2.00. Because the market has a straight line demand curve, we know that Marginal Revenue = $10.00 - .004Q (i.e. MR is also straight line with the same intercept and twice the slope).

MR = MC means: $10.00 - .004Q = $2.00 or .004Q = $8.00 or Q = 2000 clam rolls per day, the profit maximizing output for a monopolist.

This is really all the information we need to conclude that the CGS statement is correct. A monopolist would produce 2000 clam rolls per day, more than twice as much as the 800 clam rolls per day produced under the four shop limit (c). We know, without doing any calculations, that selling 2,000 clam rolls per day will mean a lower price than selling 800 clam rolls per day so consumers will be better off under the monopoly than under the four clam shop limit.

It is worth a minute to consider what this means. In class, we said that a monopolist restricts output below the perfectly competitive output in order to increase profit. In (c) officials further restricted output below the monopoly output. If you do the calculations, you will see that total profit with four clam shops is less than total profit under the monopolist but officials were not looking to maximize profit. Rather, they wanted to establish a particular design for how the beach should look.

3) In the Aroostock Country, farmers produce green beans in a perfectly competitive industry. All farms have identical technologies with these characteristics:

- A standard "U-shaped" average cost curve, etc.

- Minimum average cost is $.50 per pound of beans which occurs at an output of 1000 pounds of beans.

- The farms are all small and no farm can produce more than 2000 pounds of beans.

The Aroostock agricultural extension service is experimenting with a new bean seed which may be more productive than seeds now in use. To give the new seeds a fair test, the county government runs an experiment in which it distributes unmarked packages of seeds to all farmers now in the industry. Ninety percent of the farmers will get the old seeds. Ten percent of the farmers will get only new seeds. If the new seeds work, they will reduce a farm's average and marginal cost curves by exactly $.10 cents per pound at every point on each curve.

a) Using side-by-side diagrams draw the short run equilibrium for a typical green bean farm and for the green bean industry before the experiment. In your drawings, include as much detail as the information permits and explain how you are defining short run.

Answer: for the typical farm, P = MC = min AC at $.50 per pound which occurs at Q = 1,000 lbs. Industry has long run flat supply curve (= minimum AC of firms = $.50/lb) up to equilibrium point and then upward sloping after that reflecting the sum of the MC curves of firms currently in the industry. By short run, we mean that no firms have a chance to enter or leave the industry.

b) (15 points) Assuming the seeds work, use drawings to show how the experiment will change your short-run equilibrium in (a) for: (i) a farmer who gets the old seeds (ii) a farmer who gets the new seeds and (iii) the green bean industry.

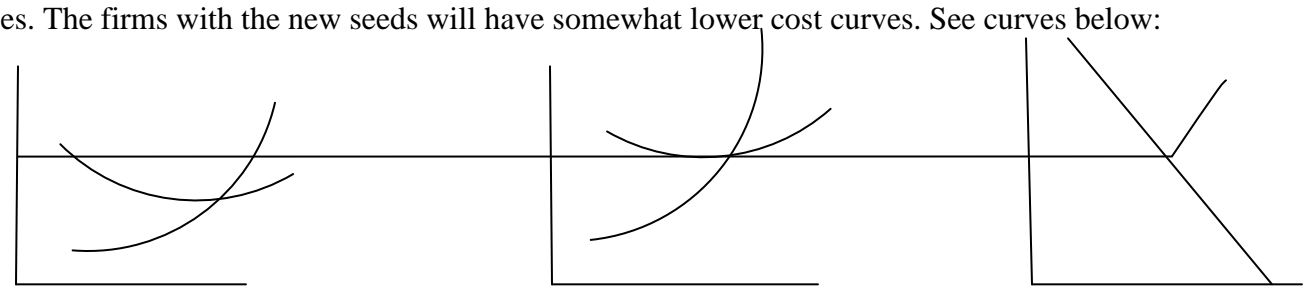

Answer: This is a simple version of perfect competition where different firms have different cost curves. The firms with the new seeds will have somewhat lower cost curves. See curves below:

New Seeds Old Seeds Industry

As you can see, farms with the new seeds will have lower cost curves. They (like all farmers) will set P = MC to maximize profits. That means they will be producing a little more than they had produced before but since the increase is small and only 5% of the farms get the new seeds, we can say, roughly that industry supply doesn't change. So price stays the same at $.50/lb = min AC of the 95% of firms that have the old seeds. New firms make a profit, old firms break even as before.

c) (12 points) Suppose that the seeds do not work as planned and, in fact produce no green beans at all. Using words and illustrations where appropriate, briefly describe the <u>short run</u> effect on (i) a farmer who gets the old seeds (ii) a farmer who gets the new seeds and (iii) the green bean industry.

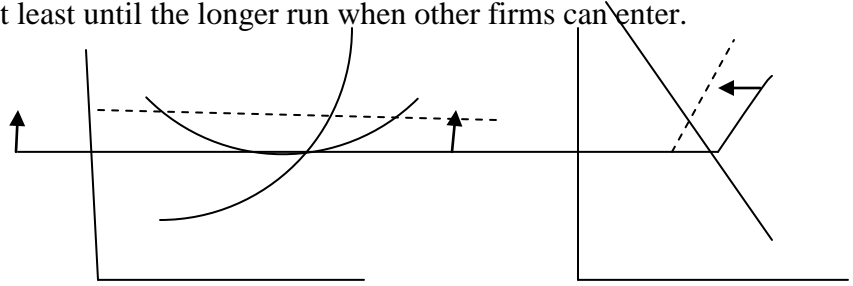

Answer: Short run effects: farmers who get the new seeds produce nothing so they go out of business. Since they are not producing anything, industry supply has now shrunk by roughly 5 percent. The industry supply curve moves in and so prices rise. Farms with old seeds see higher price and make a profit (new P = MC) at least until the longer run when other firms can enter.

Old Seeds Industry

(As shown in the graph, industry supply curve moves in because farms with the new seeds are now producing nothing. The price rises correspondingly.

4) New York City strictly limits the number of taxi cabs on the street by requiring that each cab have an official medallion and the city government controls the supply of medallions. In other cities – e.g. Washington, DC - essentially anyone who wants to operate a licensed taxi can do so by paying a modest fee to the city's taxi bureau. In other words, in DC, entry into the industry is very easy and so the industry is highly competitive.

Assume that DC has a standard downward sloping demand curve for taxi rides with both an elastic and an inelastic range. To simplify the analysis, let us assume that all taxi cab rides charge the same price regardless of distance, and that the price is determined by supply and demand.

a) In general terms, describe the main factors that will determine the long run equilibrium price of a taxicab ride in DC

Answer: Assume that all cabs have similar costs curves. Since entry of new cabs into the industry is very easy, we would expect the price of a cab ride to decline to the point where the price = minimum average cost of the typical cab and all cabs will be breaking even.

If you want to get fancy and assume that cabs have different costs, then the price will equal the minimum average cost of the least efficient cab in the is in the industry and all other cabs will make profits (rents) that go to the factor that is causing their cost curves to be lower – e.g. more skilled drivers, etc. The bottom line is that it is the cost curve of either the typical cab (identical technologies) or the marginal cab (different technologies) that determines the long run equilibrium price.

b) Explain whether this DC equilibrium price will occur on the elastic portion of the demand curve or the inelastic portion of the demand curve. If you do not have enough information to answer the question, explain why

Answer: We don't have enough information. We know from (a) that entry forces the price down to the minimum average cost of a cab. There is no particular connection between the cost curves of the cab and the shape of the demand curve – i.e. where it is elastic or inelastic.

c) Suppose, instead, that the DC city government decides to run the taxicab industry as a monopoly, limiting the number of cabs to produce the profit maximizing number of rides for the industry. Will the resulting price lie on the elastic or inelastic portion of the demand curve for taxicab rides? Explain. If you do you not have enough information to answer the question, explain why.

Answer: This is an example of a more general idea: A monopolist can never maximize profit on the inelastic portion of the demand curve. We can show this by looking at formulae or by using common sense. Using formulae, we know profit maximization occurs where MR = MC. We also know that the inelastic portion of a demand curve corresponds to negative marginal revenue. Negative marginal cost is basically impossible (it would mean that producing more units would reduce TOTAL cost) so MR = MC won't happen at a quantity where the demand curve is inelastic.

The common sense argument goes like this. Suppose a monopolist is producing output on an inelastic portion of the demand curve. She knows that if she cuts back quantity on an inelastic portion of the demand curve (i.e. raising her price) Total Revenue will increase. She also can assume that is she cuts back on quantity, her Total Cost will decrease. Put these effects together and they indicate that if she cuts back quantity profits will improve. In other words, if she is on an inelastic portion of the demand curve, she can always improve profits by reducing the quantity produced (which means moving back toward the elastic portion of the demand curve.)

****

MIT OpenCourseWare
http://ocw.mit.edu

11.203 Microeconomics
Fall 2010

For information about citing these materials or our Terms of Use, visit: http://ocw.mit.edu/terms.